education

Department:
Education
REPUBLIC OF SOUTH AFRICA

NATIONAL SENIOR CERTIFICATE

GRADE 12

GEOGRAPHY P1

FEBRUARY/MARCH 2010

ANNEXURE

This annexure consists of 11 pages.

Copyright reserved

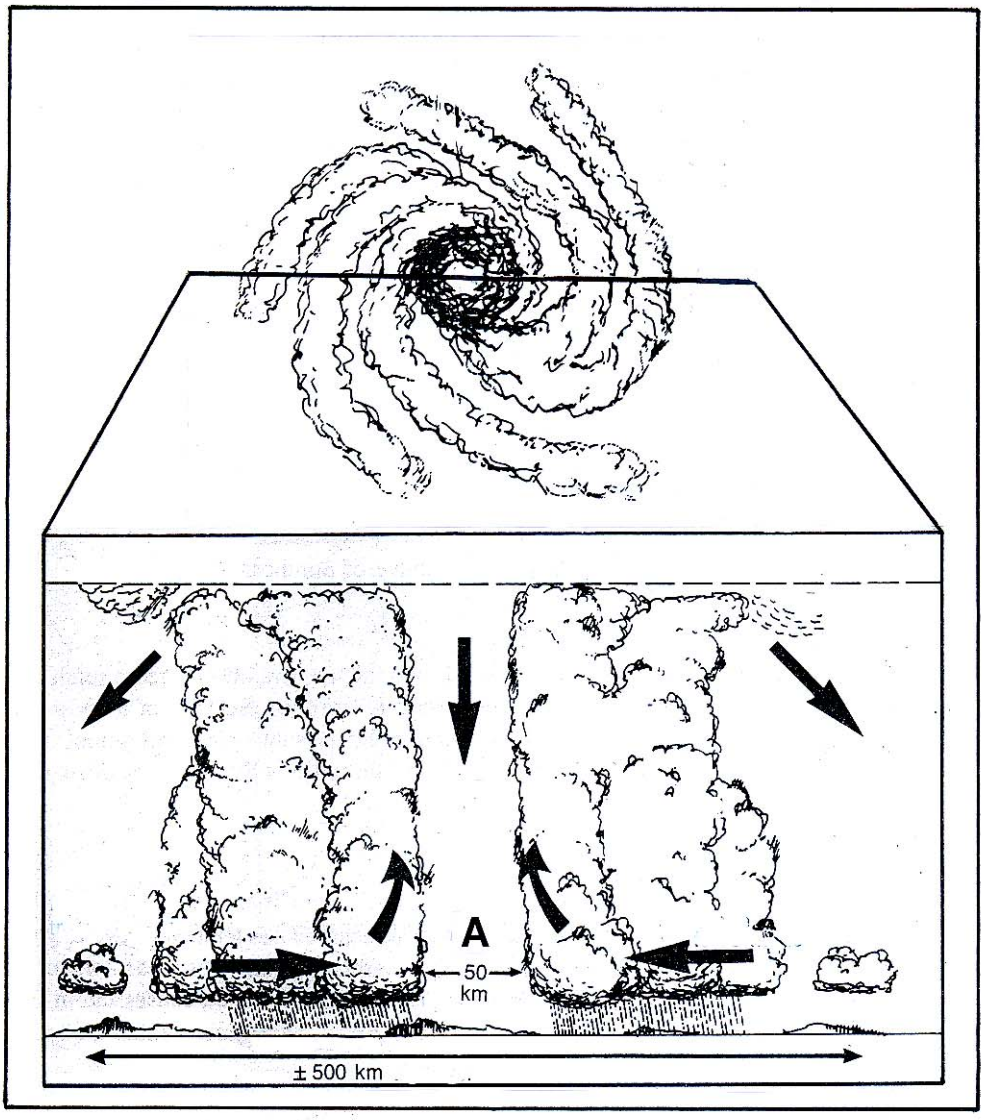

FIGURE 1.1 **FIGUUR 1.1**

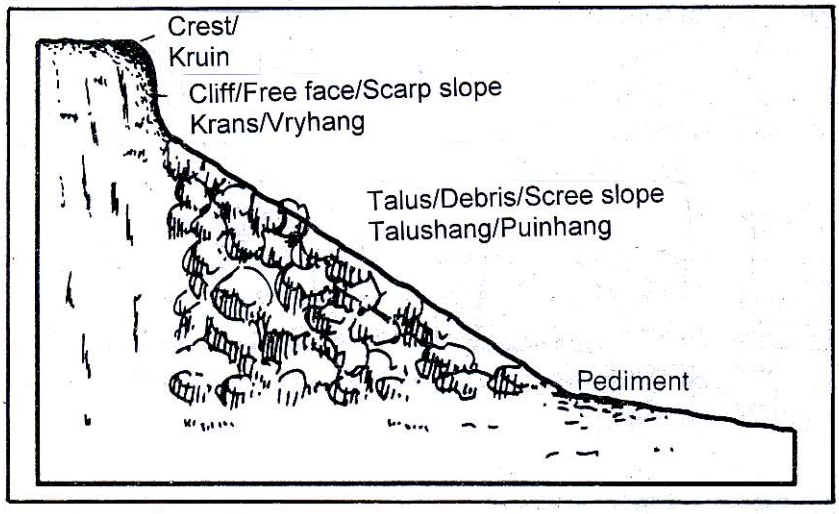

FIGURE 1.2 **FIGUUR 1.2**

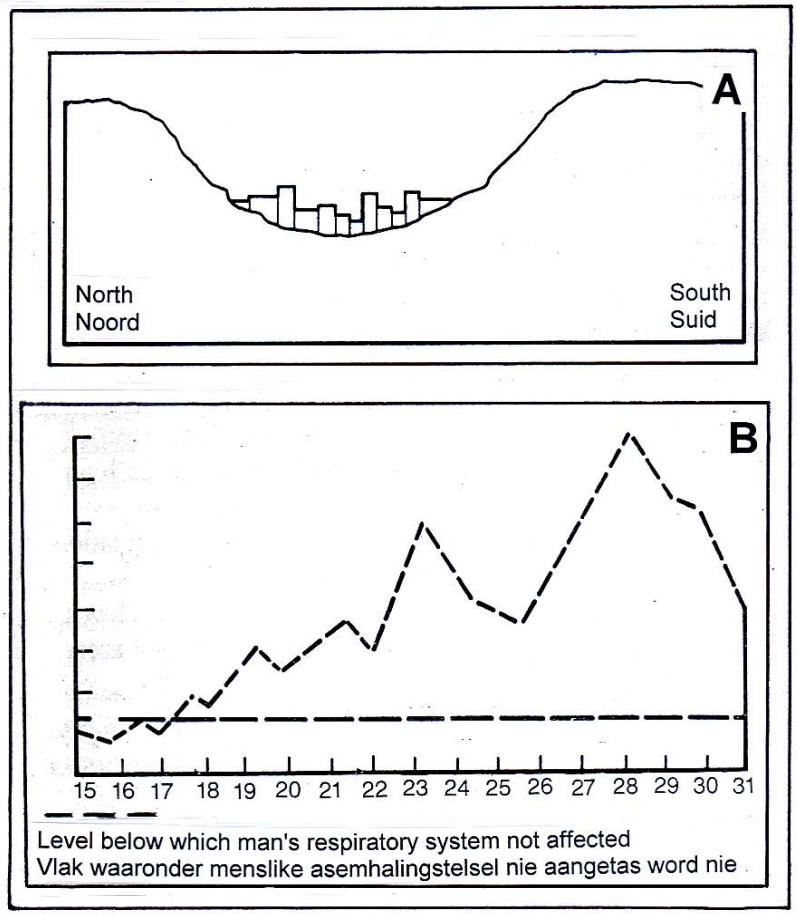

FIGURE 1.3 **FIGUUR 1.3**

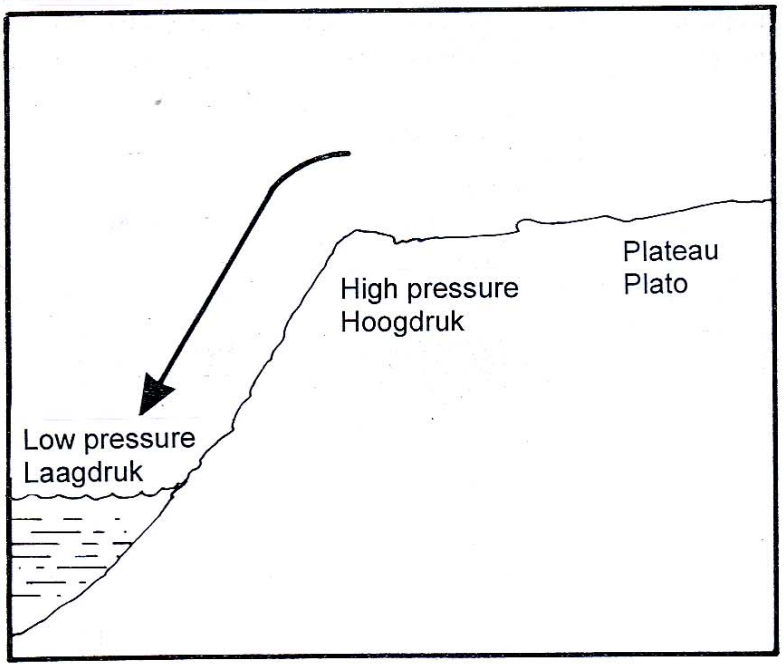

FIGURE 1.4 **FIGUUR 1.4**

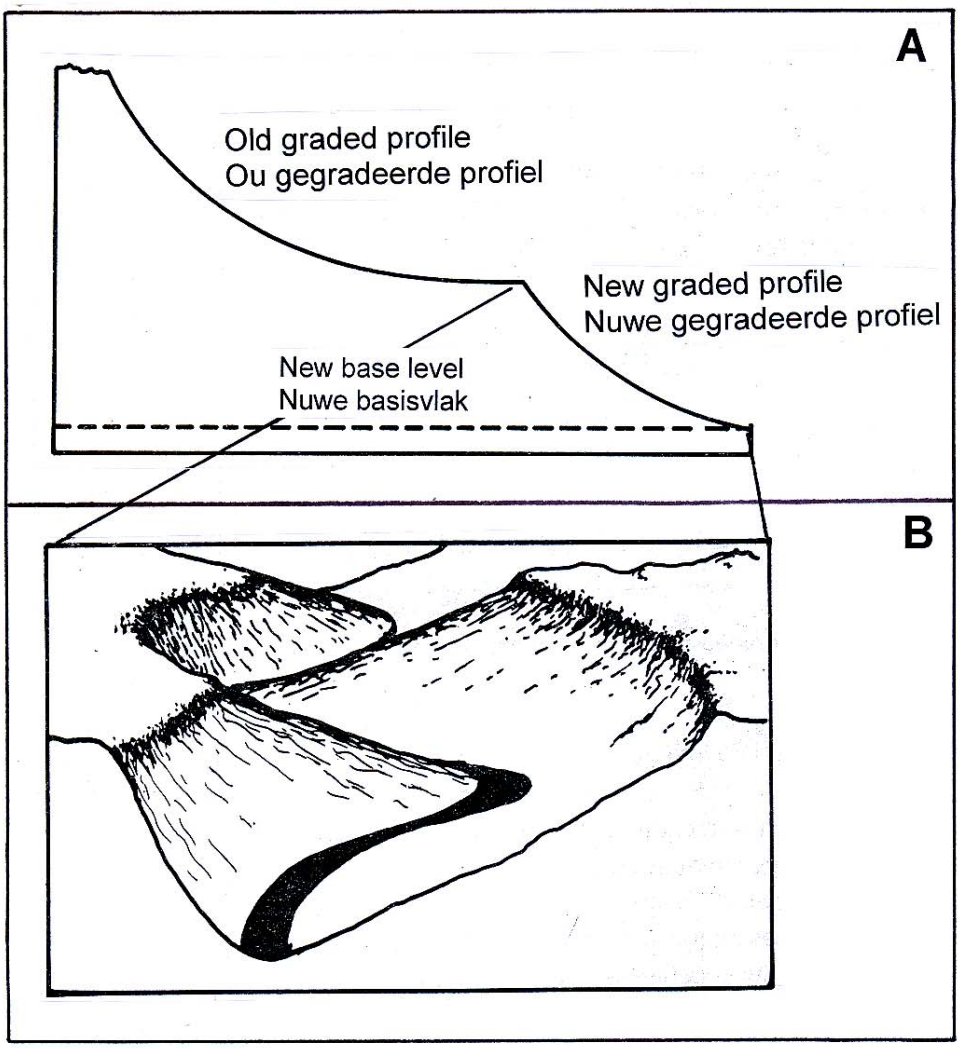

FIGURE 1.5 FIGUUR 1.5

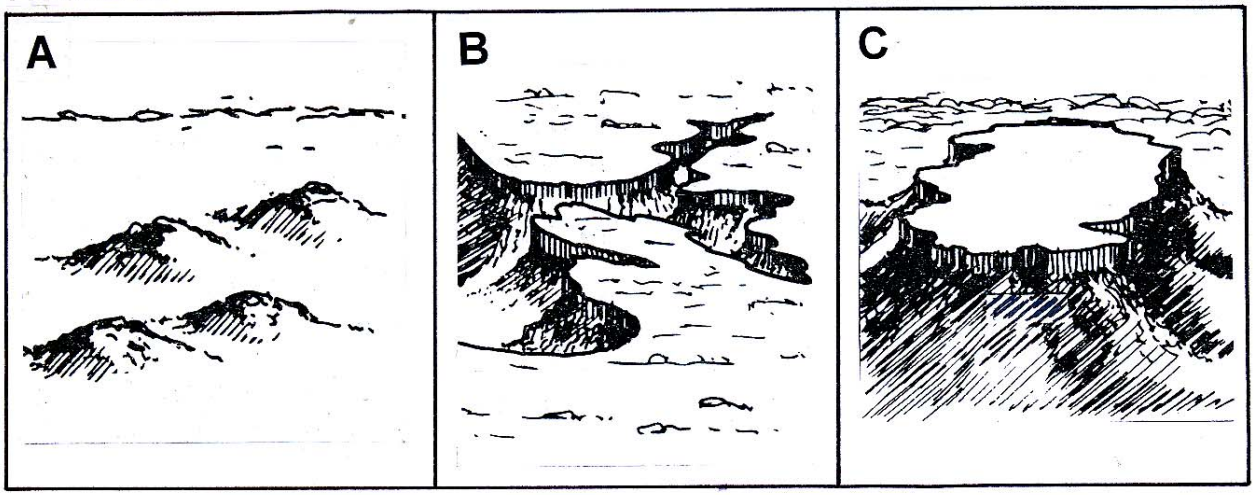

FIGURE 1.6 FIGUUR 1.6

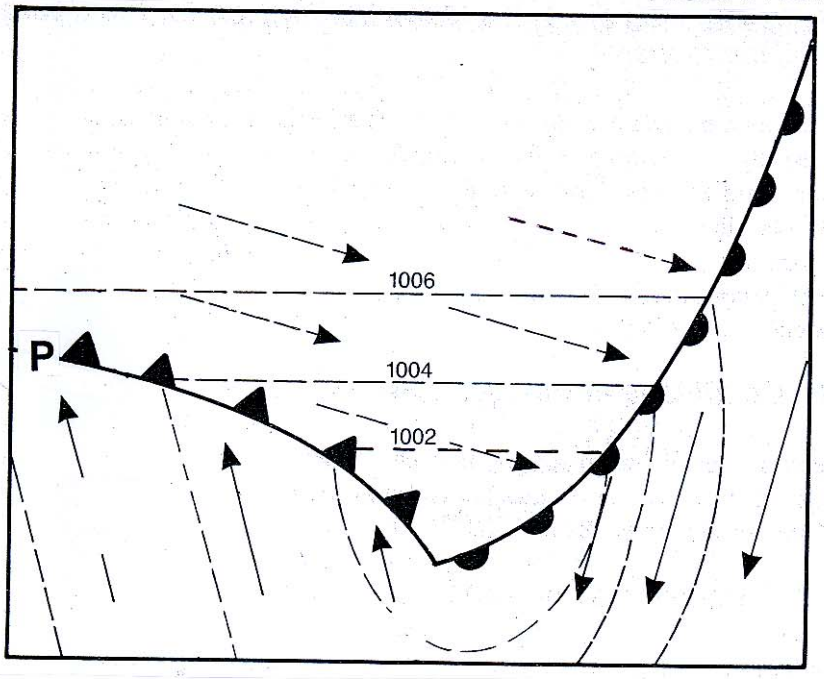

FIGURE 2.1 FIGUUR 2.1

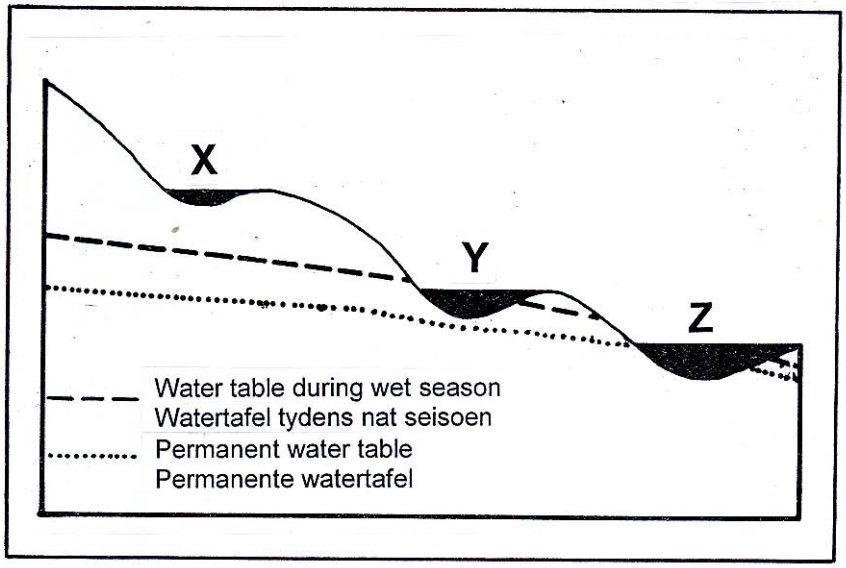

FIGURE 2.2 FIGUUR 2.2

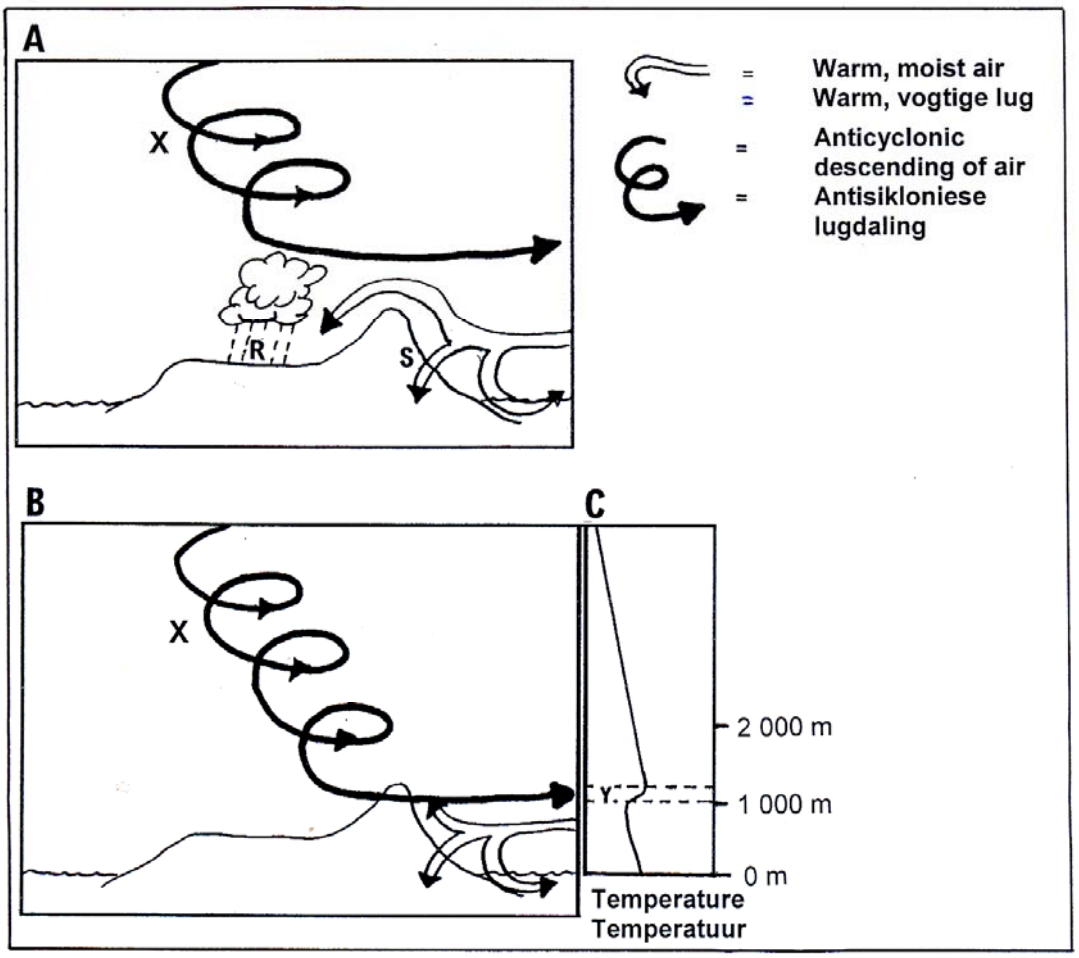

FIGURE 2.3 FIGUUR 2.3

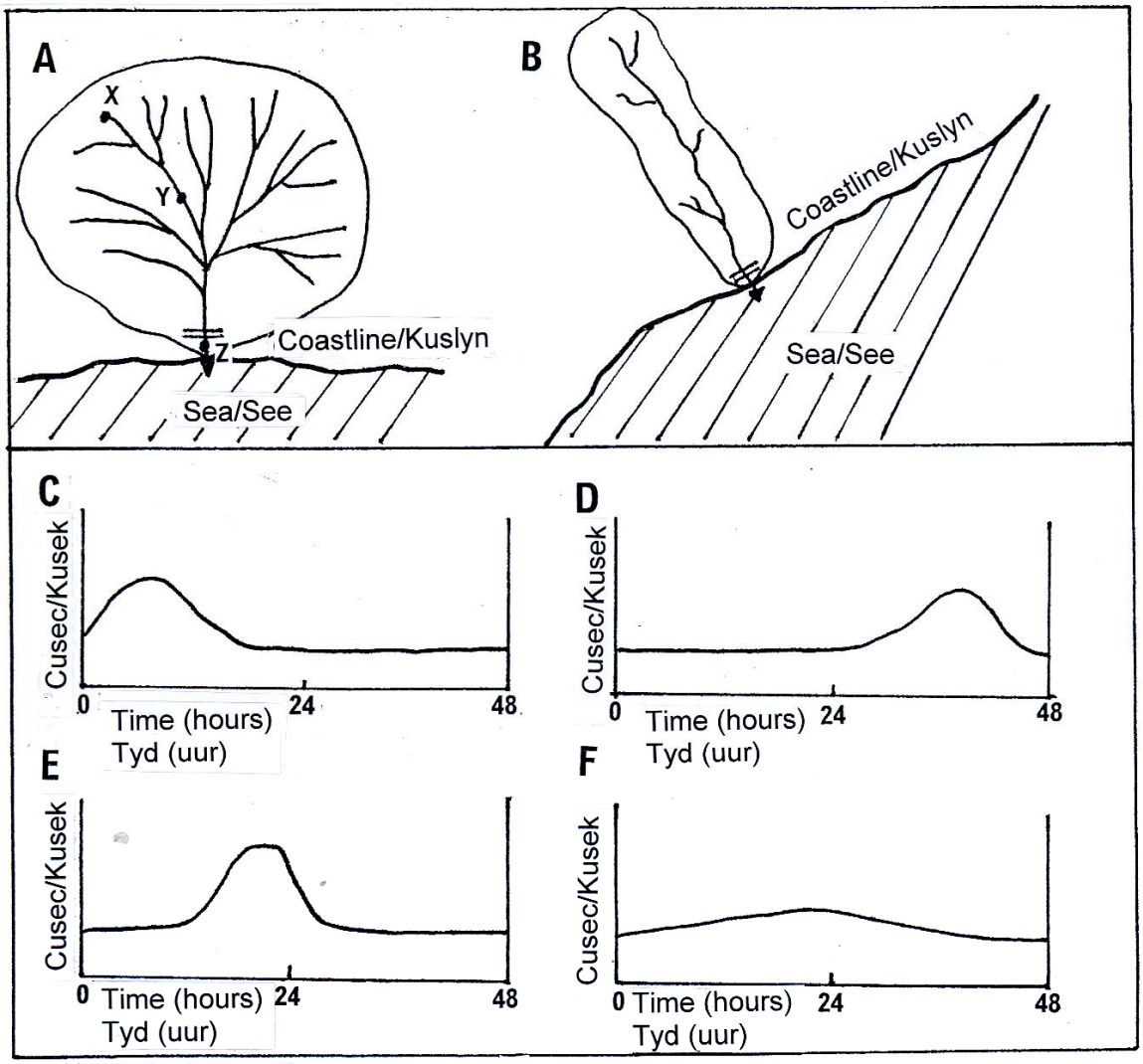

FIGURE 2.4 FIGUUR 2.4

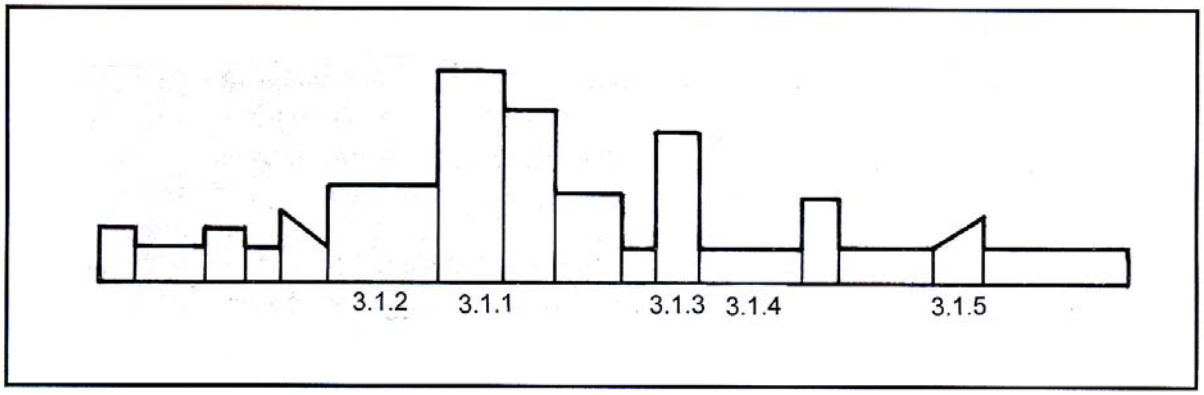

FIGURE 3.1 **FIGUUR 3.1**

TABLE 3.2 **TABEL 3.2**

	AREA (km²)	POPULATION BEVOLKING	POPULATION DENSITY/km² BEVOLKINGS-DIGTHEID/km²	URBANISED VERSTEDELIK (%)	CONTRIBUTION TO GDP (%) BYDRAE TOT BBP (%)
SOUTH AFRICA SUID-AFRIKA	1 398 088	46 888 200	33,5	48,3	100
WESTERN CAPE WES-KAAP	154 463	4 645 600	30,1	86,5	13,2
EASTERN CAPE OOS-KAAP	200 893	7 039 300	35,0	32,6	7,5
NORTHERN CAPE NOORD-KAAP	417 345	902 300	2,2	73,0	2,2
FREE STATE VRYSTAAT	148 117	2 953 100	19,9	54,1	7,1
KWAZULU- NATAL	105 406	9 651 100	91,6	37,6	14,7
NORTH WEST NOORDWES	129 876	3 823 900	29,4	31,6	6,9
GAUTENG	18 939	9 018 000	476,2	96,0	36,9
MPUMALANGA	88 529	3 219 900	36,4	31,2	8,3
LIMPOPO	134 520	5 635 000	41,2	9,1	3,1

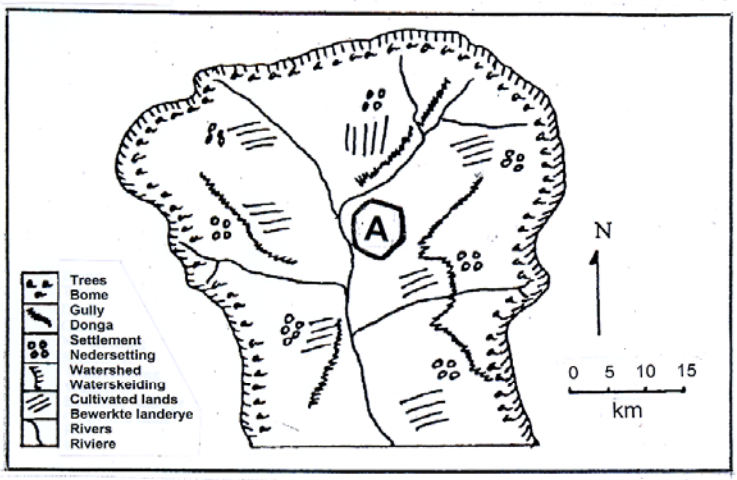

FIGURE 3.3 FIGUUR 3.3

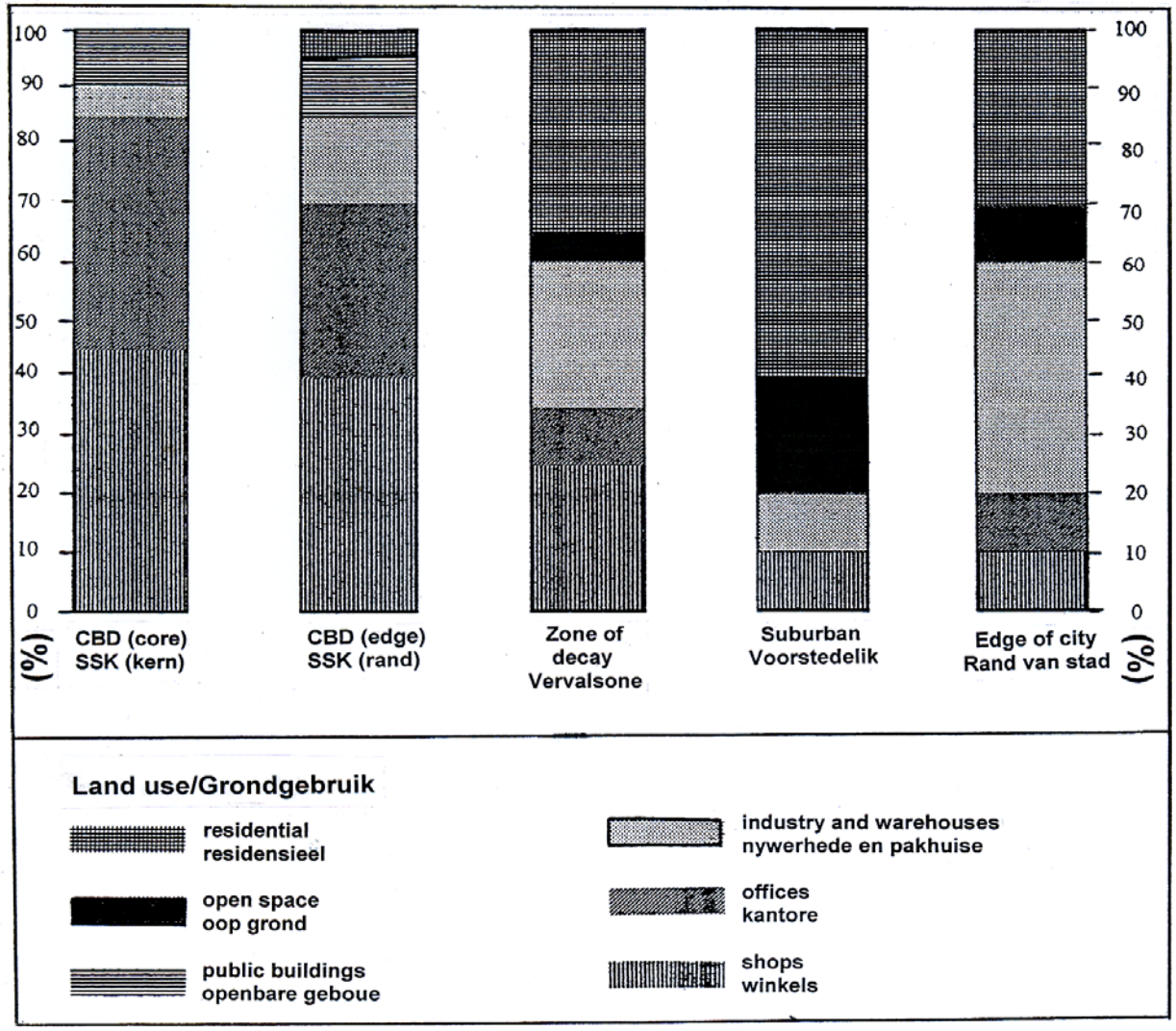

FIGURE 3.4 FIGUUR 3.4

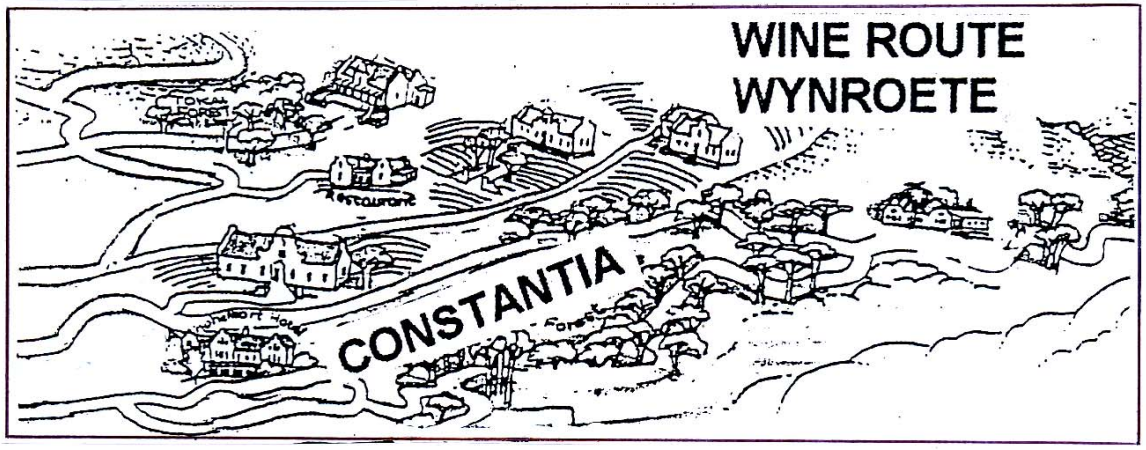

FIGURE 3.5 **FIGUUR 3.5**

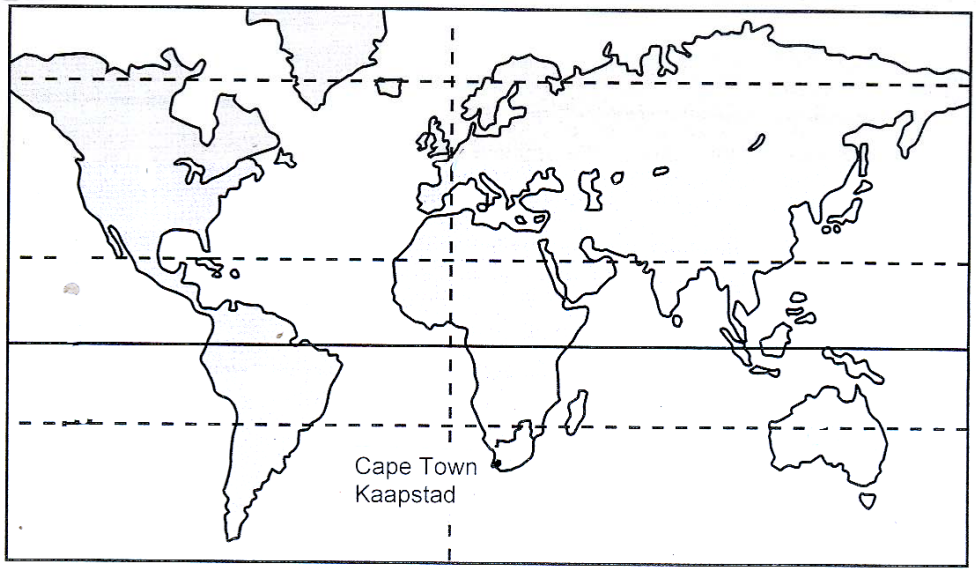

FIGURE 3.6 **FIGUUR 3.6**

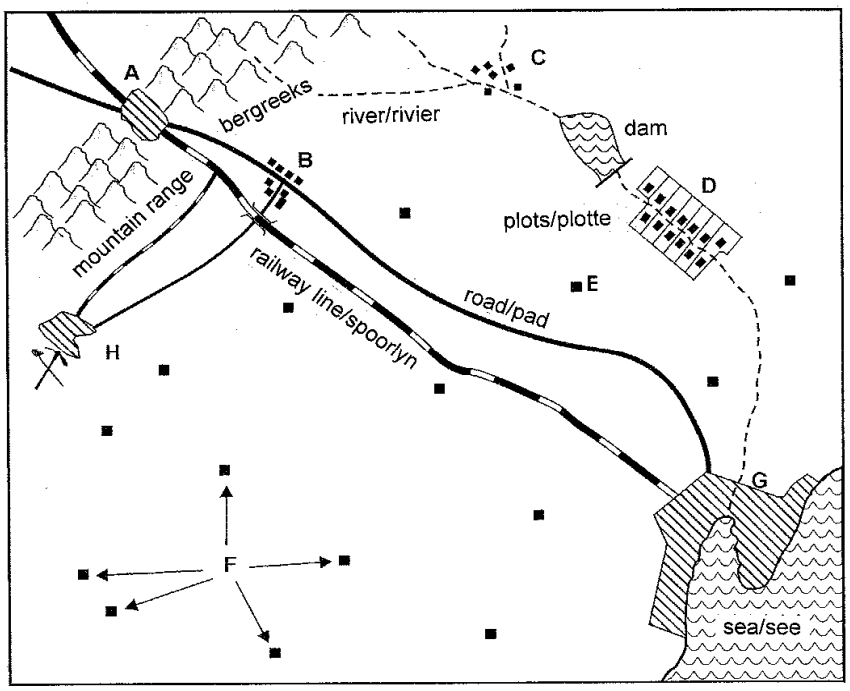

FIGURE 4.1 **FIGUUR 4.1**

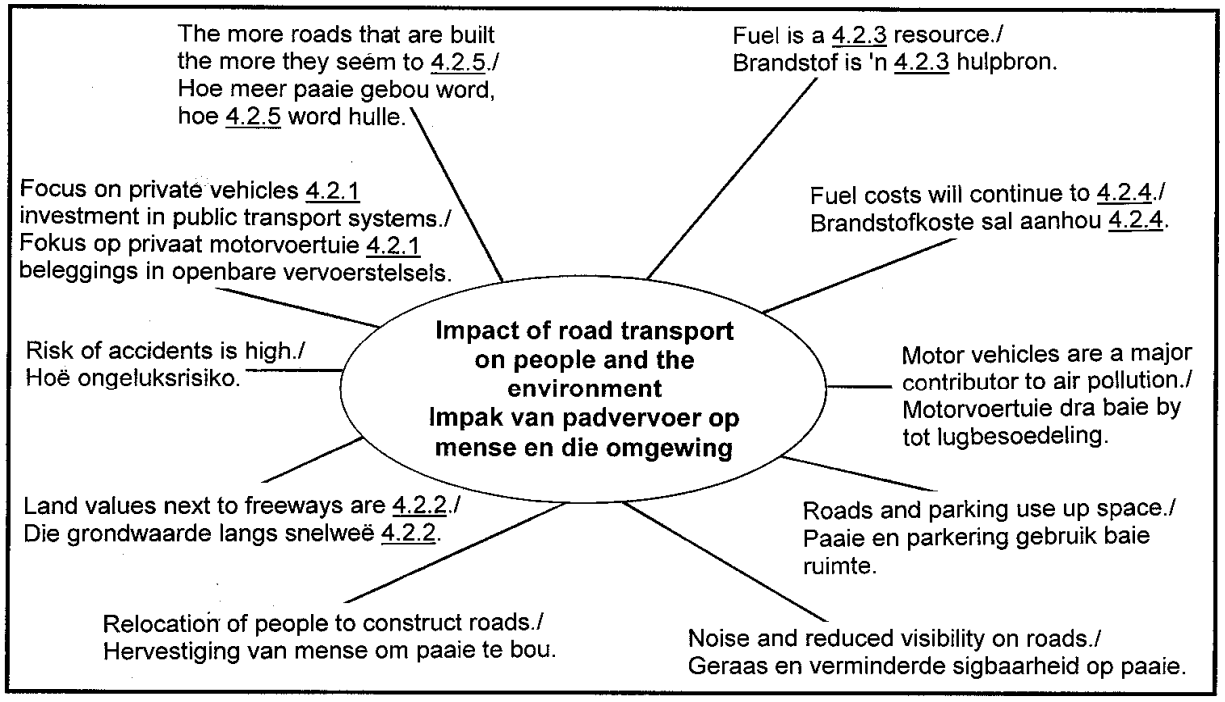

FIGURE 4.2 **FIGUUR 4.2**

Copyright reserved