Using a small stone, find the path from start to end by moving along the blocks in which the value of the tens is 2.

end	12	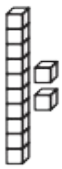	twenty four	25
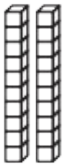	twenty seven	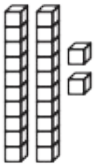	28	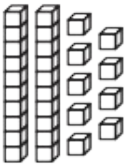
22	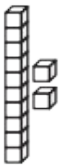	two	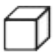	14
start	sixteen	18	nineteen	20

Property of Teach SA