Using a small stone, find the path from start to end by moving along the blocks in which the value of the tens is 2.

start	2 1	eleven	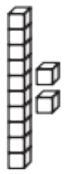	13
7	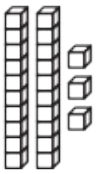	twenty five	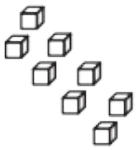	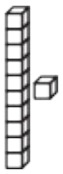
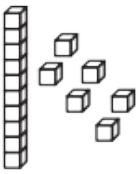	14	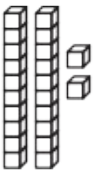	twenty four	19
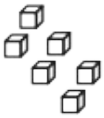	five	15	six	end

Property of Teach SA